Meaning of multiplication

Grade 2 Multiplication Worksheet

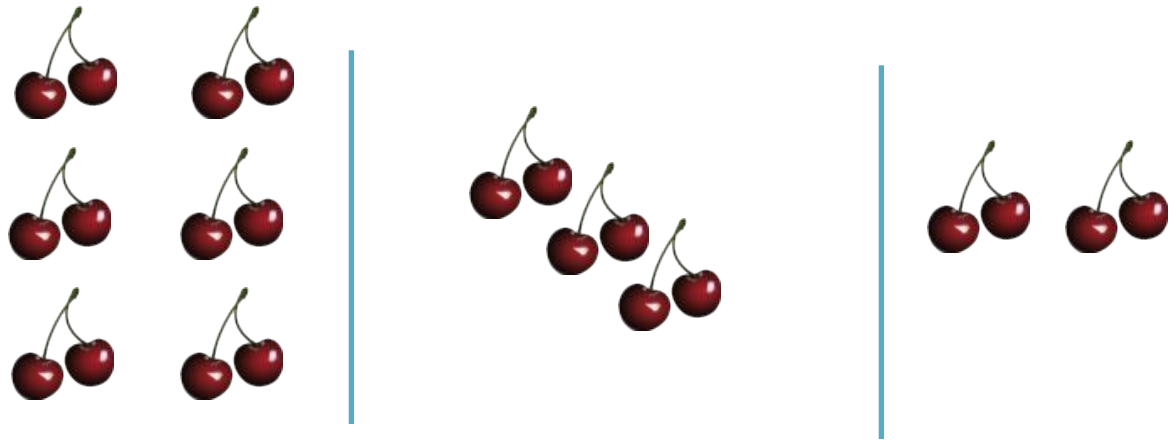

Circle the group of objects that match the equation:

$$6 \times 2 = 12$$

How many cherries are there in that group? ___

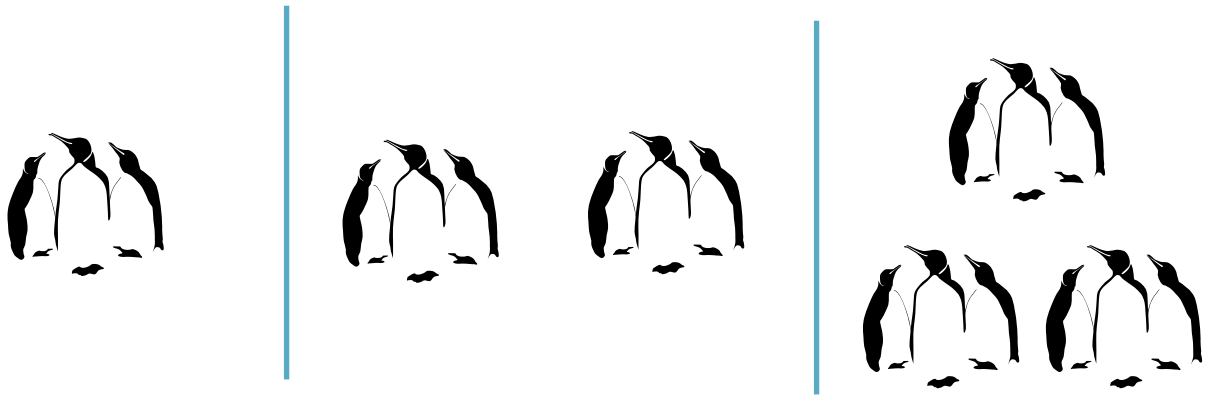

$$2 \times 3 = 6$$

How many penguins are there in that group? ___

Meaning of multiplication

Grade 2 Multiplication Worksheet

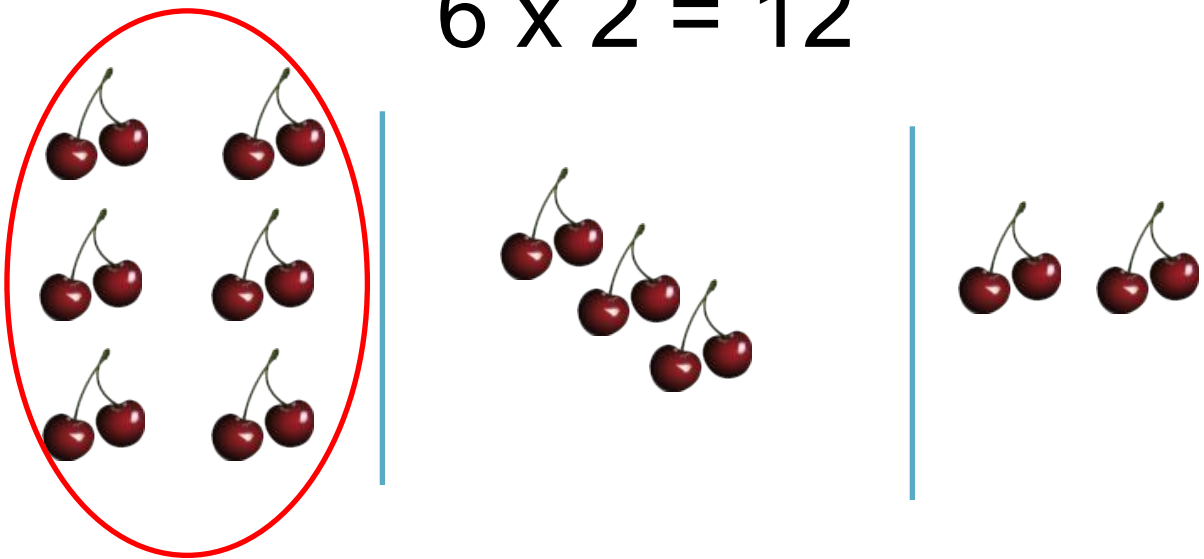

Circle the group of objects that match the equation:

$$6 \times 2 = 12$$

How many cherries are there in that group? 12

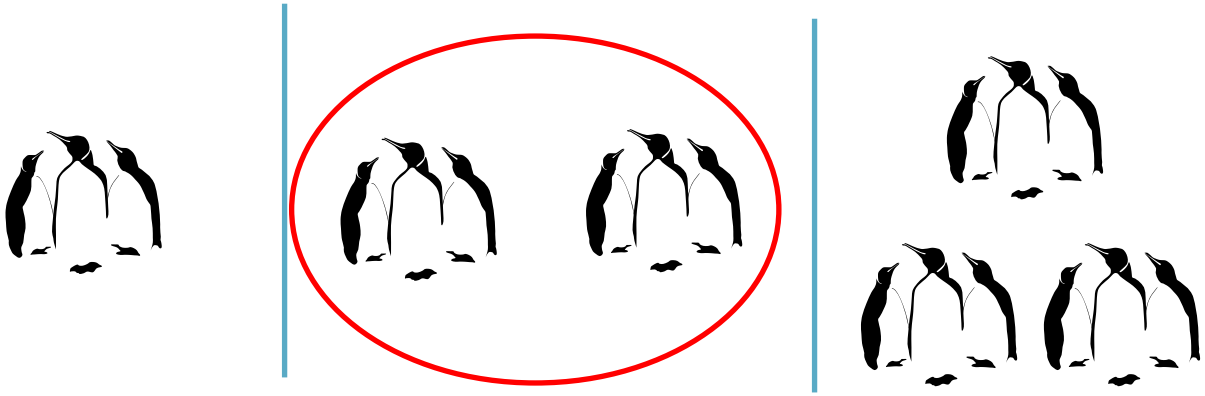

$$2 \times 3 = 6$$

How many penguins are there in that group? 6